MAT 681: MORE GAME THEORY HOMEWORK

1.

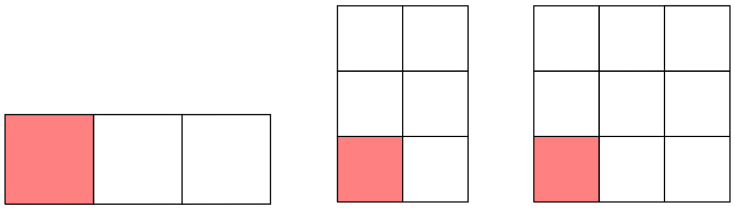

Find the value of each game of Chomp.

(a) (b) (c)

2.

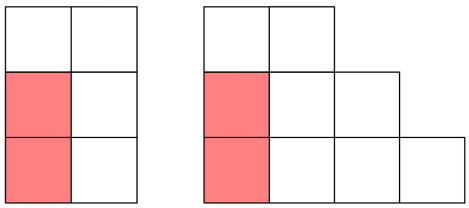

Find the value of each game of Generalized Chomp / Ideal Nim.

(a) (b)

3. Show first that the Ideal Nim games of this pattern are all zero.

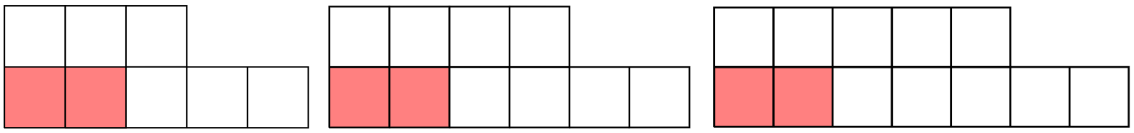

Then show that the following Ideal Nim game is *also* zero.

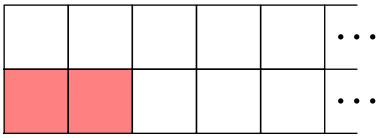